Winkelarten erkennen

Ordne die Winkel der entsprechenden Winkelart zu. Schreibe die Nummern in die Tabelle.

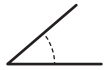 spitzer Winkel	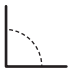 rechter Winkel	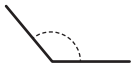 stumpfer Winkel	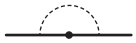 gestreckter Winkel	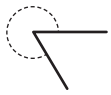 überstumpfer Winkel	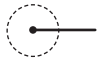 Vollwinkel

① 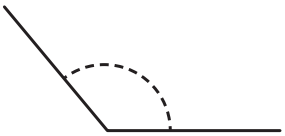

② 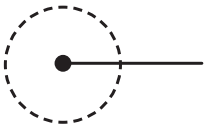

③ 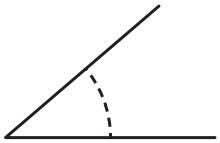

④ 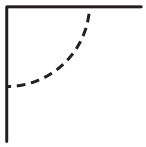

⑤ 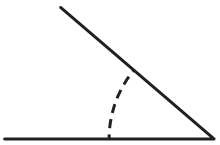

⑥ 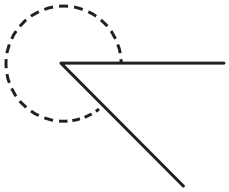

⑦ 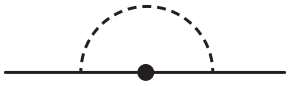

⑧ 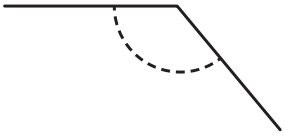

⑨ 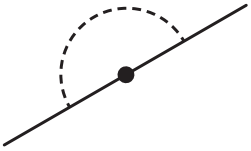

⑩ 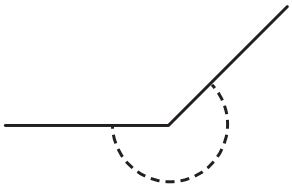

⑪ 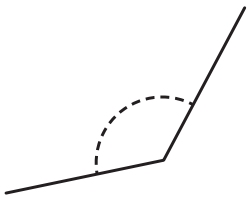

⑫ 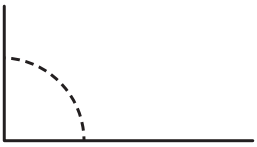

⑬ 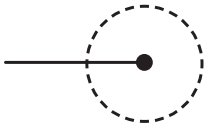

⑭ 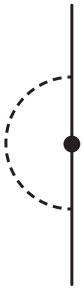

⑮ 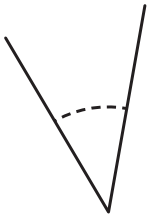

© Lehrerbüro

Winkelarten erkennen

Um welche Winkelart handelt es sich? Notiere.

1 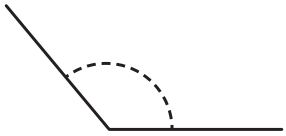

2 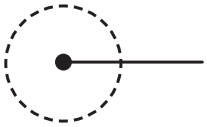

3 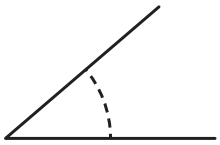

4 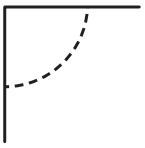

5 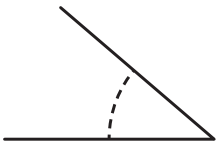

6 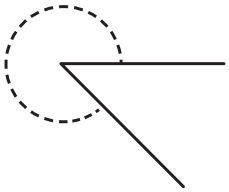

7 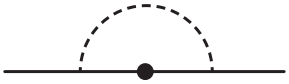

8 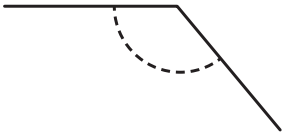

9 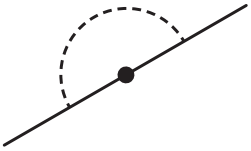

10 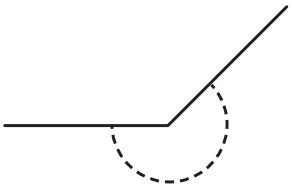

11 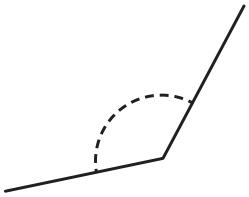

12 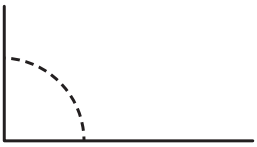

13 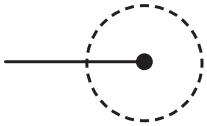

14 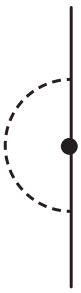

15 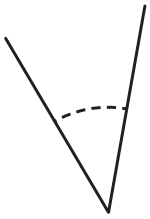

© Lehrerbüro